



Practice Final No. 2

Name _____

Circle the mistakes. Recopy correctly to the right. Identify key.

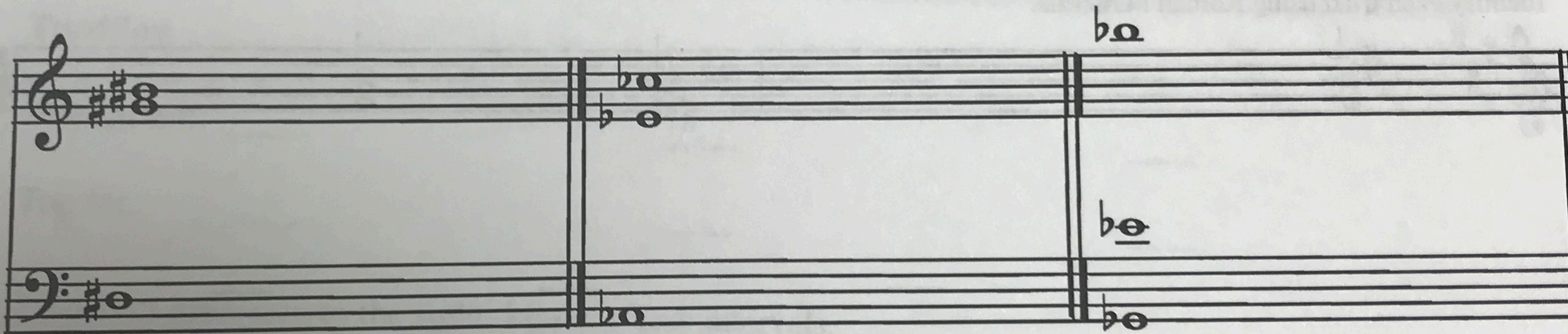


Key _____



Key _____

Identify each triad, inversion, and interval as indicated.



Triad/Inv. _____

Bottom Int. _____

Top Int. _____

Construct inversion to the right. Identify both intervals

